RENEWABLE ENERGY MATCHING

1.

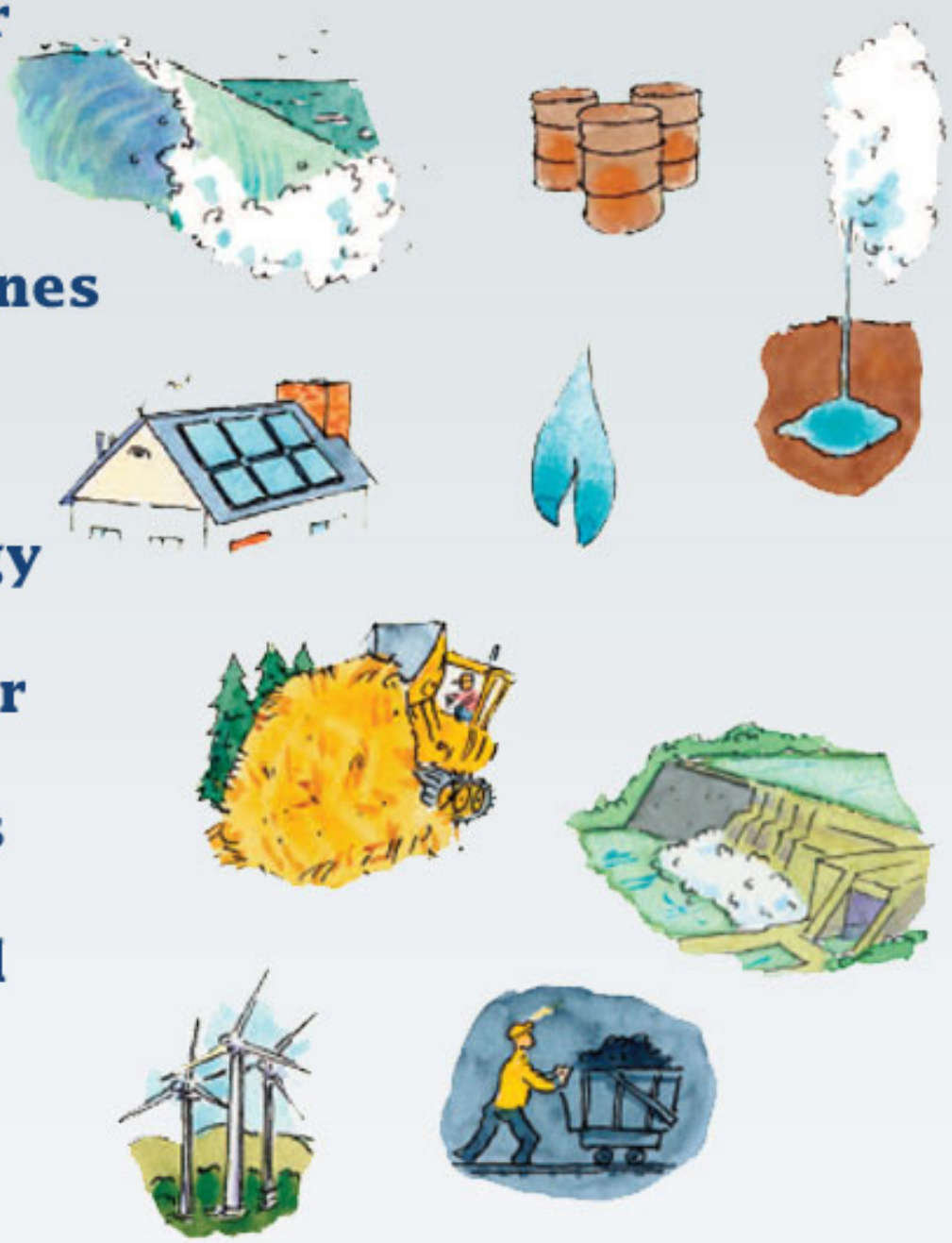

Draw a line to match each energy source with its picture.
2. Circle the renewable energy pictures.

Solar Power

Coal

Wind Turbines

Oil

Wave Energy

Hydropower

Natural Gas

Geothermal

Biomass

© 2024 Culver Media, LLC

Answer Key:

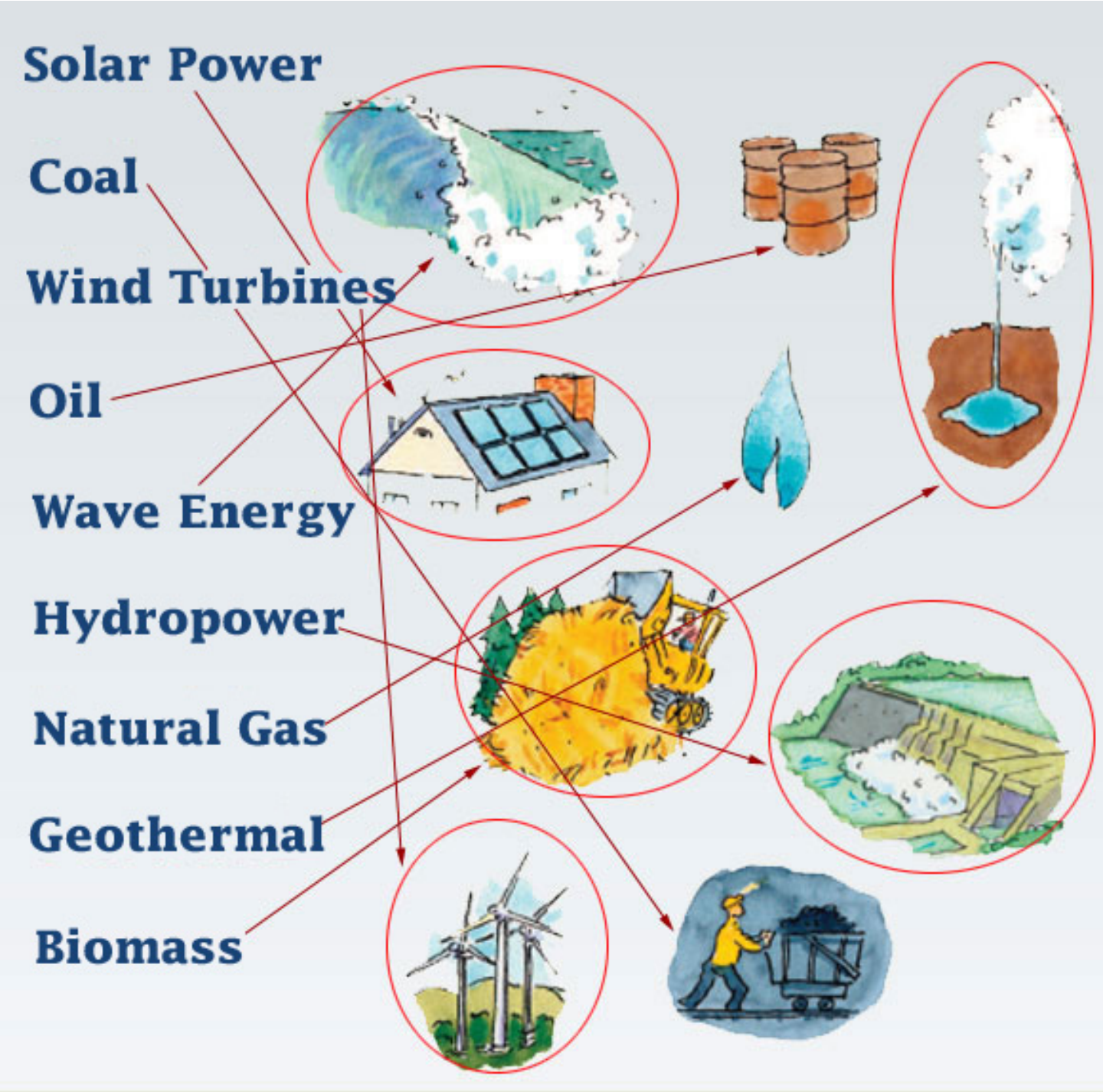

© 2024 Culver Media, LLC